Name_____

Identifying Major and minor Triads 1

Score

Write the names of the notes in the circles and then provide the name of the chord in the space above the keyboard.

1 :

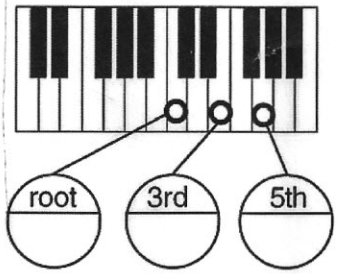

Chord of _____

2 :

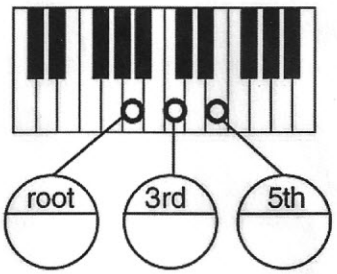

Chord of _____

3 :

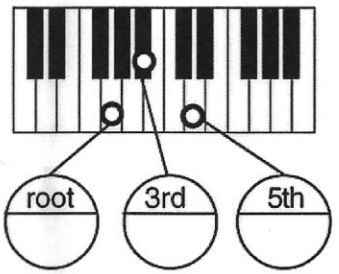

Chord of _____

4 :

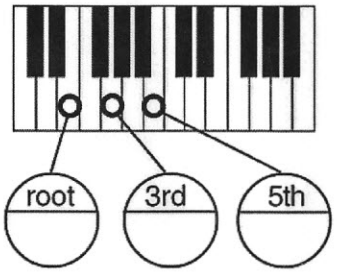

Chord of _____

5 :

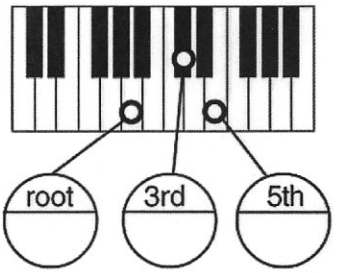

Chord of _____

6 :

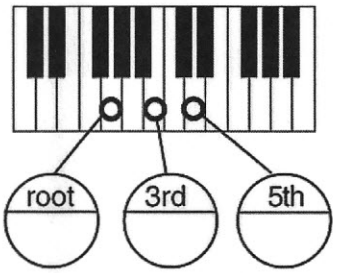

Chord of _____

7 :

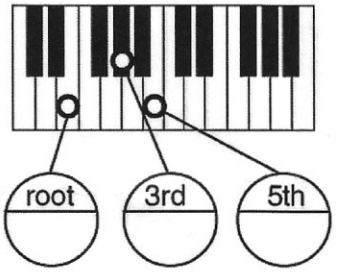

Chord of _____

8:

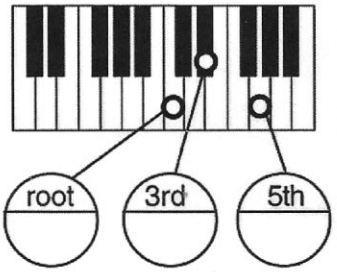

Chord of _____

9 :

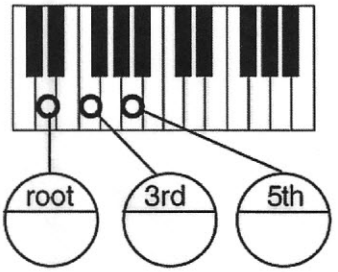

Chord of _____

10 :

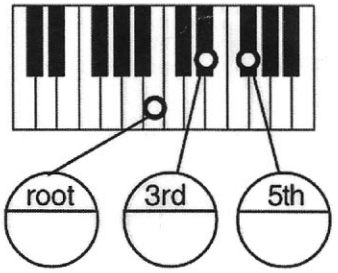

Chord of _____

11 :

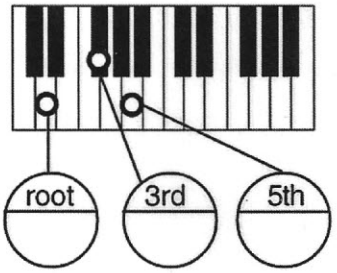

Chord of _____

12 :

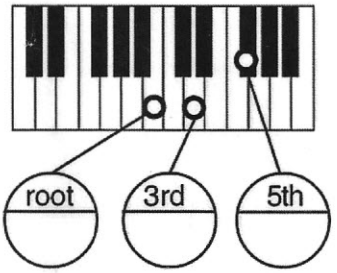

Chord of _____